Name _____

Read about measuring volume and temperatures in your book

Read the level of the liquid in each of the graduated cylinders below. Write the correct volume on the line below each graduated cylinder.

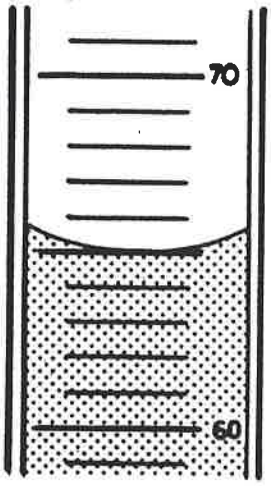

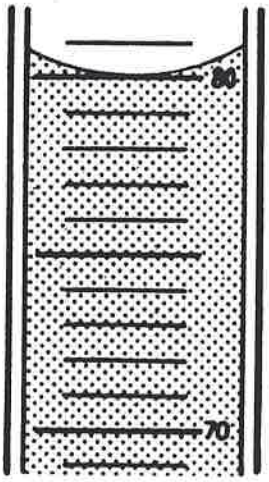

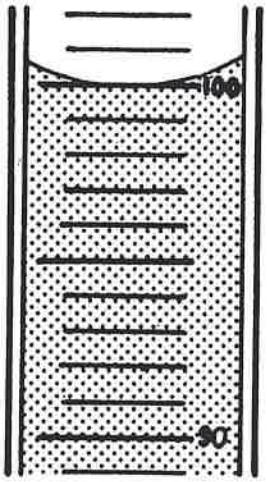

mL _____ _____ _____

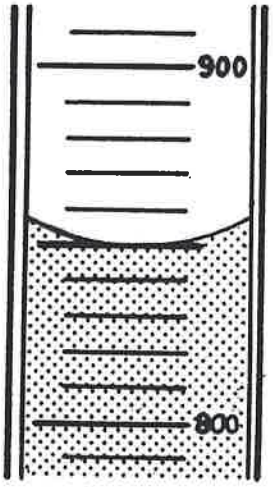

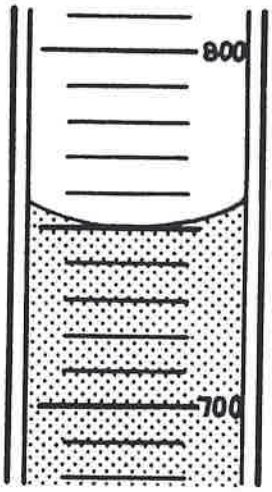

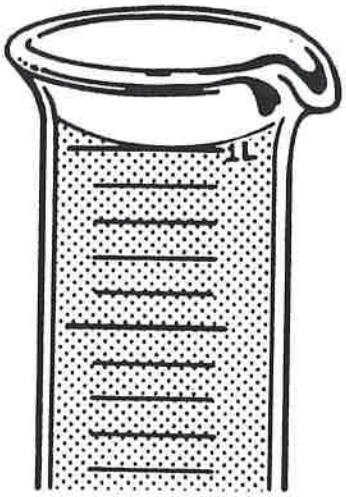

_____ _____ _____