Name: _____

Identifying Lab Equipment

Directions: Complete the chart for each of the following Lab Equipment items.

Equipment Name	**Lab Equipment**	**Function (What it Does)**
Beaker	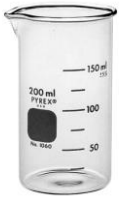	
Glass Slide	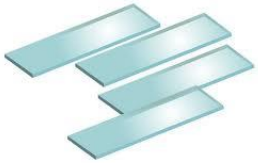	
Cover Slip	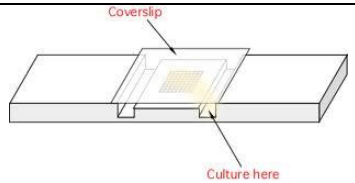	
Forceps	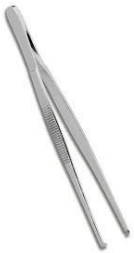	

Graduated Cylinder	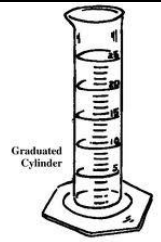	
Hand Lens	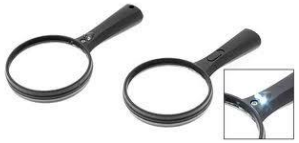	
Microscope	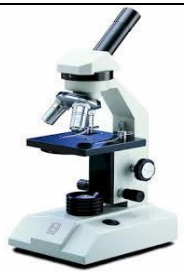	
Medicine Dropper	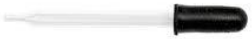	
Petri Dish	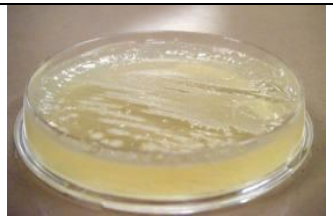	

Probe	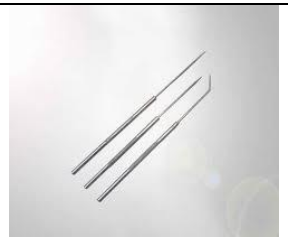	
Metric Ruler	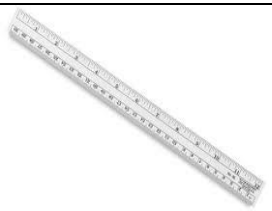	
Safety Goggles	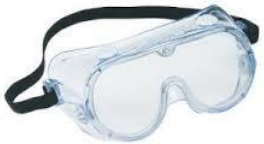	
Test Tube	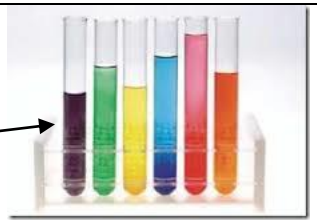	

Test Tube Rack	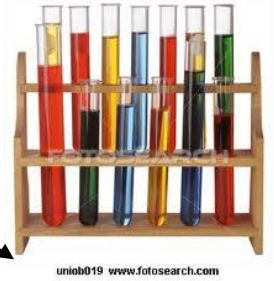	
Thermometer	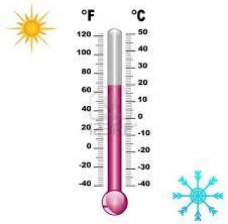	
Funnel	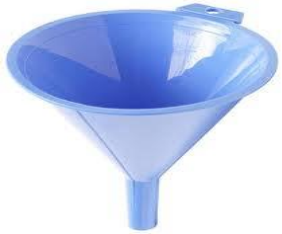	
Pipette	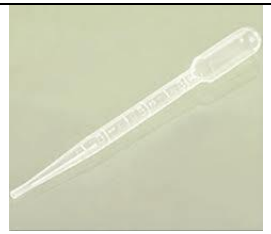	